1

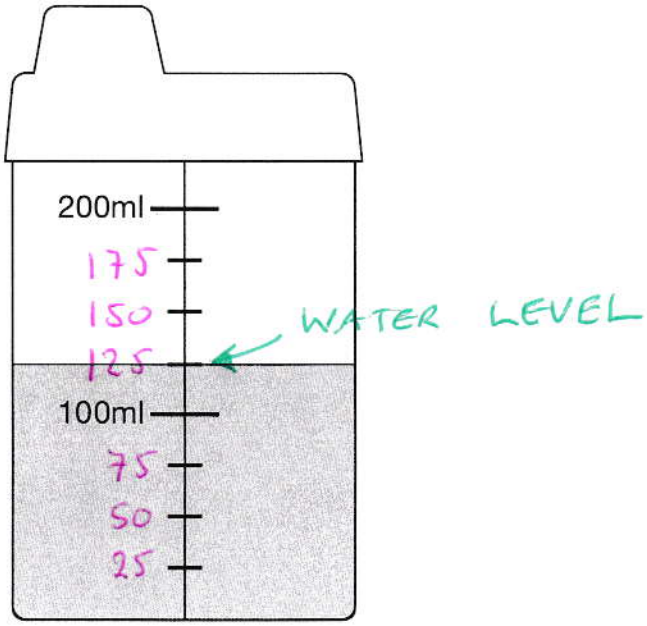

[2006]

Here is a baby's drinking cup.

How many millilitres of water are in the cup?

125 ml

[1 mark]

2

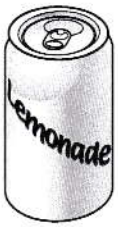

[Extra]

Which value completes the sentence? Tick (✓) the correct box

A **can of drink** holds about ...

- [✓] 0.3 litres [300ml]
- [ ] 3 litres
- [ ] 30 litres
- [ ] 300 litres

[1 mark]

Contains public sector information licensed under the Open Government Licence v3.0
www.nationalarchives.gov.uk/doc/open-government-licence

3

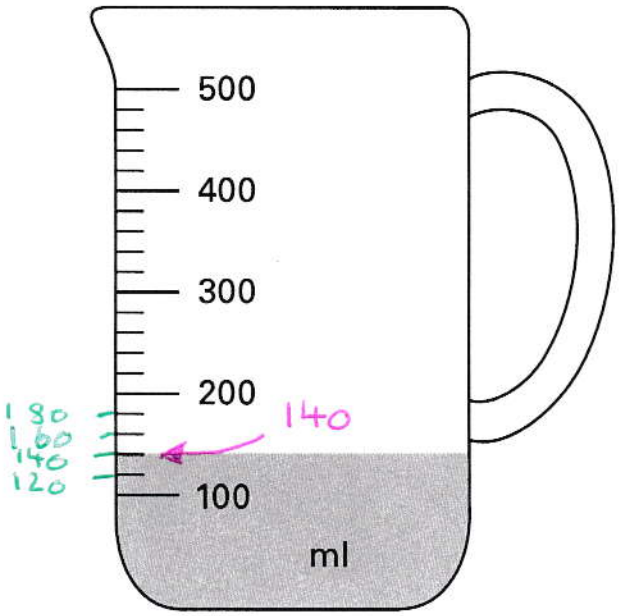

[2004]

Mr Khan makes a blackcurrant drink for a party.

He pours blackcurrant squash into a jug.

How much water must he add to make **500 millilitres** of drink?

500
− 140
360

360 ml

[1 mark]

4

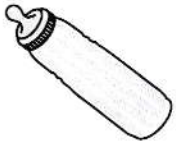

[Extra]

About how much milk does a baby's bottle hold?

Tick (✓) the correct answer.

- [ ] 3 millilitres [A TEASPOON IS 5ml]
- [✓] 300 millilitres

- [ ] 3 litres
- [ ] 300 litres

[1 mark]

5

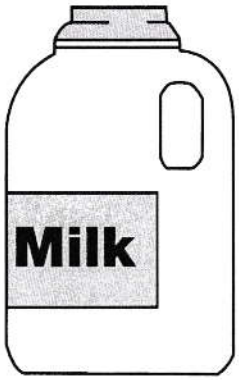

[2017]

A bottle contains 568 millilitres of milk.

Jack pours out **half a litre.**

500ml

How much milk is left?

568 - 500

68 ml

[1 mark]

6

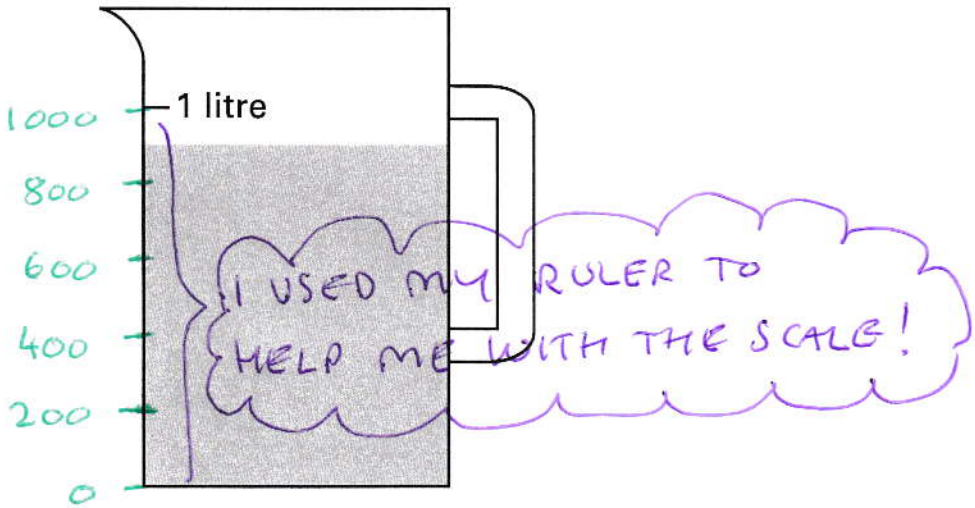

[Extra]

Sophie poured some water out of a litre jug.

Look how much is left in the jug.

Estimate how many millilitres of water are left.

900 ml

[ACCEPT BETWEEN 850 AND 950]

[1 mark]

7 [2013]

Megan wants to fill a bucket with water.

A bucket holds 6 litres.

A jug holds 500 millilitres.

How many jugs of water does Megan need to fill an empty bucket?

ONE JUG → $\frac{1}{2}$ LITRE

TWO JUGS → 1 LITRE

12 JUGS → 6 LITRES

12

[1 mark]

8

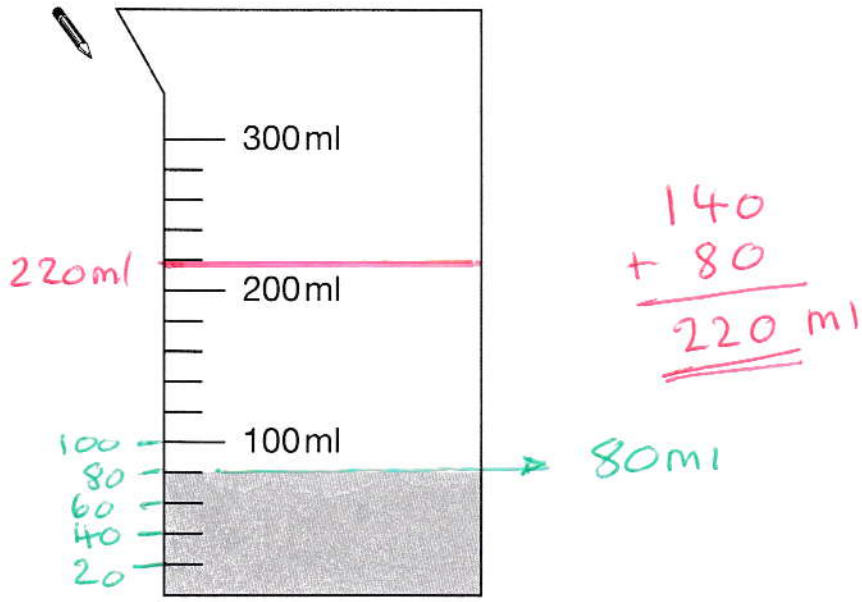

[2007]

Hassan has a jug with some water in it.

He adds another 140 millilitres of water.

Draw a line to show the new level of water.

[1 mark]

9

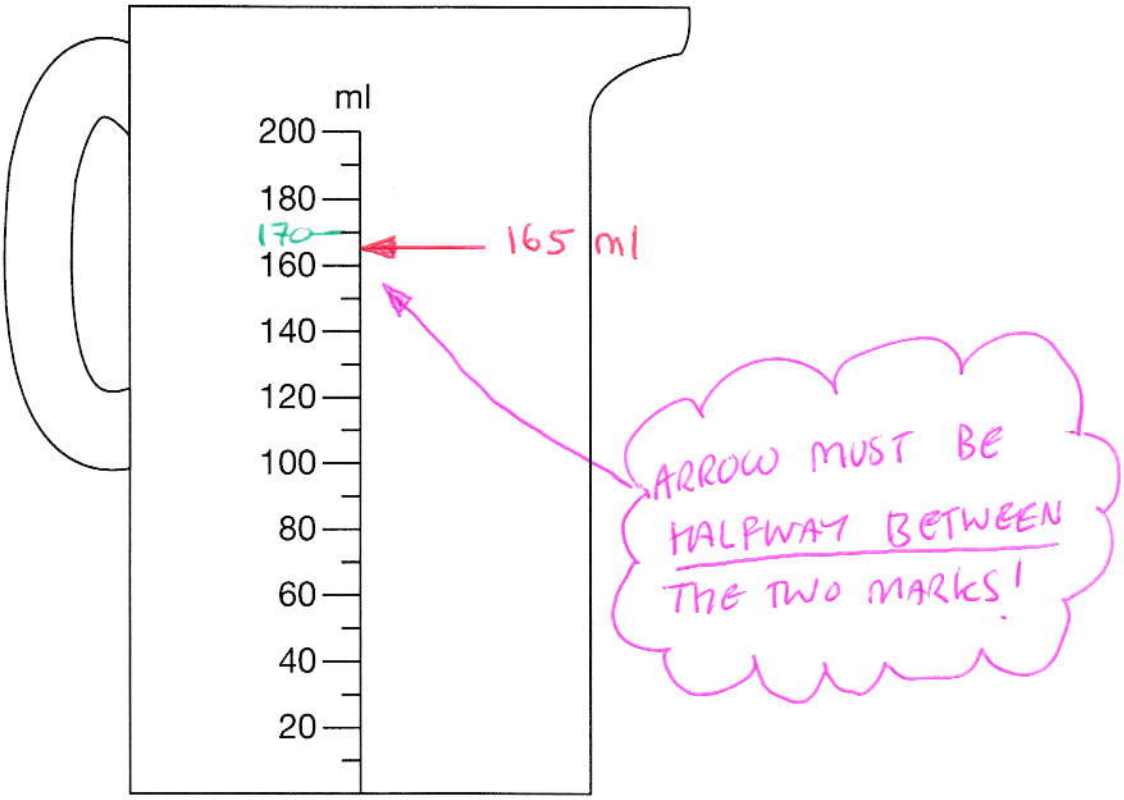

Chen pours 165 millilitres of milk into a measuring jug.

[2016S]

Draw an arrow on the jug to show the level of the milk.

[1 mark]

10

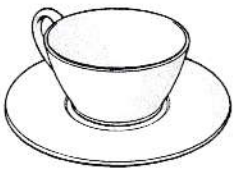

Circle **one** amount to make the sentence correct.

[Extra]

A tea cup is likely to hold about

15 ml
150 ml
1500 ml

[3 TEASPOONS!]

[1.5 LITRES!]

[1 mark]

11

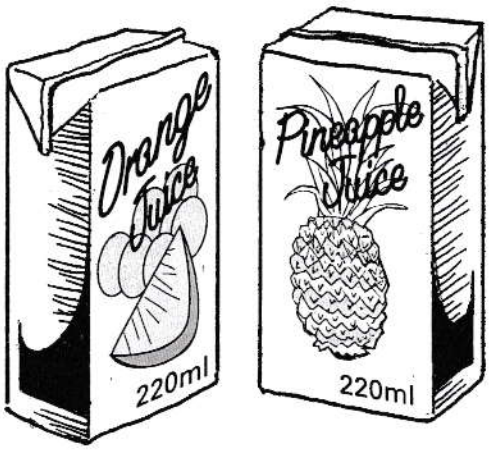

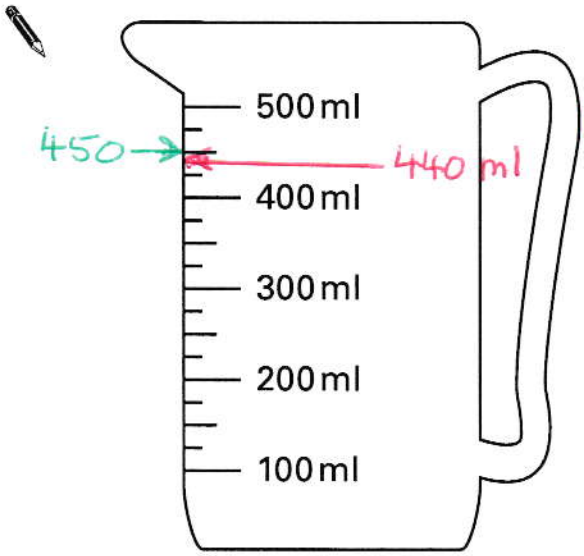

Mina has two cartons of juice.

[2002] Each carton contains **220ml**.

$$\begin{array}{r} 220 \\ \times \quad 2 \\ \hline 440 \end{array}$$

She empties them both into this jug.

Draw an arrow (→) to show the level of the mixture in the jug.

ARROW MUST BE JUST BELOW 450!

[1 mark]

12

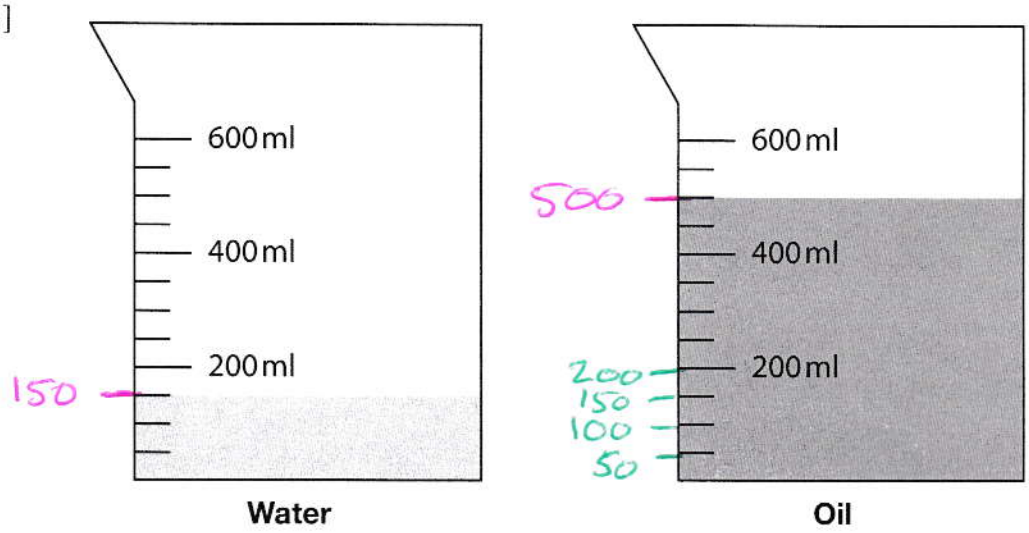

One jug contains water and the other jug contains oil.

[2015]

How much **more** oil is there than water?

500
−150
350

350 ml

[1 mark]

13

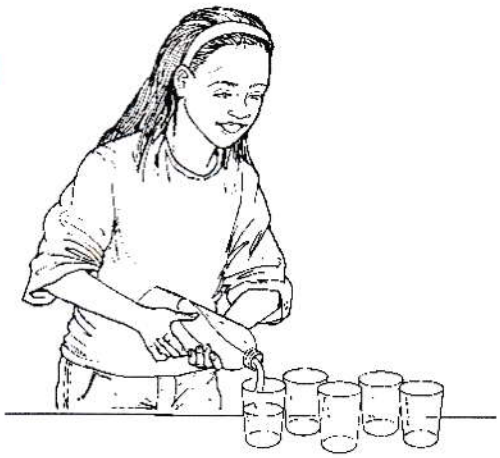

A bottle holds **1 litre** of lemonade. 1000 ml

[2003]

Rachel fills **5** glasses with lemonade.

She puts **150 millilitres** in each glass.

How much lemonade is left in the bottle?

Show your method

150
× 5
750
2

1000
− 750
250

250 ml

[2 marks]

14

[2009]

This container has 900 millilitres of water in it.

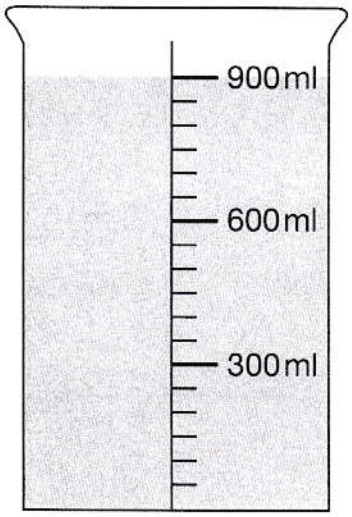

Lara pours out some water so that it looks like this.

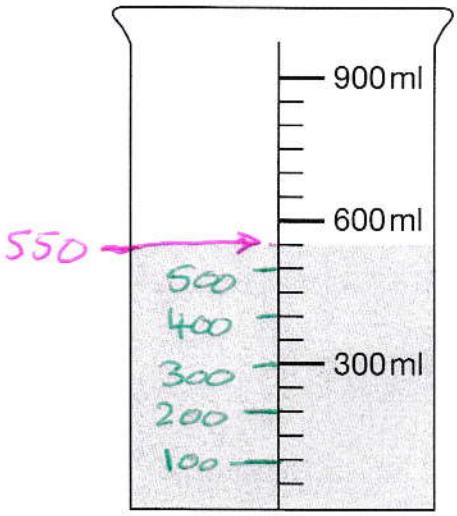

How much water has Lara poured out?

$$\begin{array}{r} 900 \\ -\ 550 \\ \hline 350 \end{array}$$

350 ml

Then she pours out another 150ml of water.

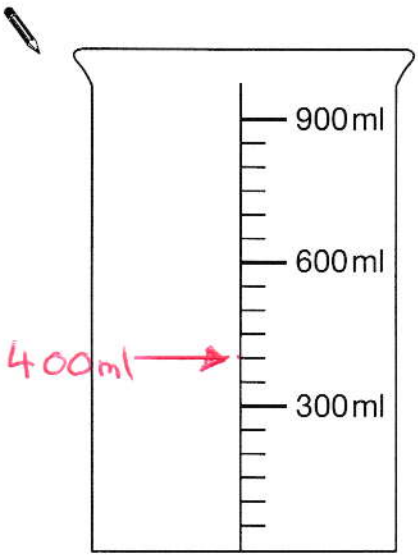

Draw an arrow (→) to show the new level of the water.

$$\begin{array}{r} 550 \\ -\ 150 \\ \hline 400 \end{array}$$

[2 marks]

15

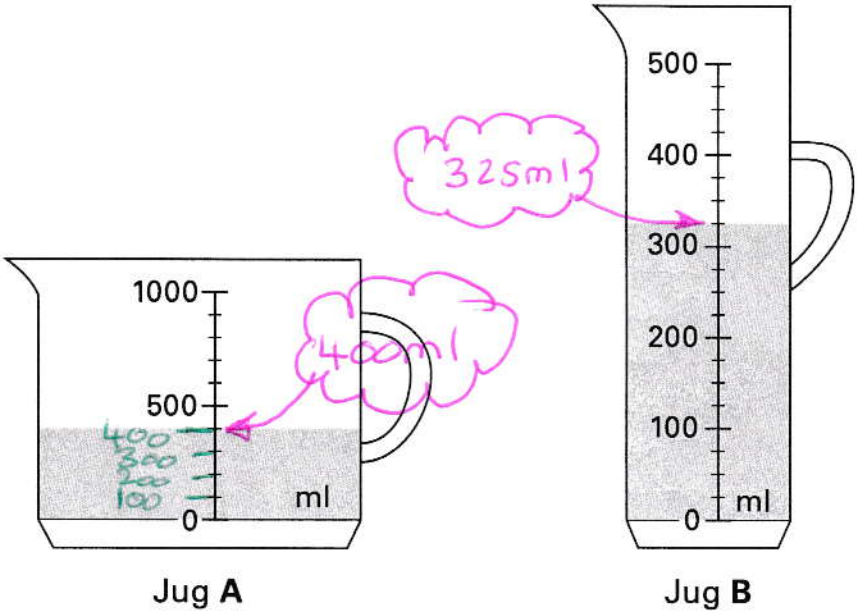

The diagram shows the volume of water in two measuring jugs.

[Extra]

Jug **A** Jug **B**

Which jug contains **more** water?

Tick (✓) A or B.

☑ A ☐ B

How much more does it contain?

Show your method

400
- 325
75

75 ml

[3 marks]

16

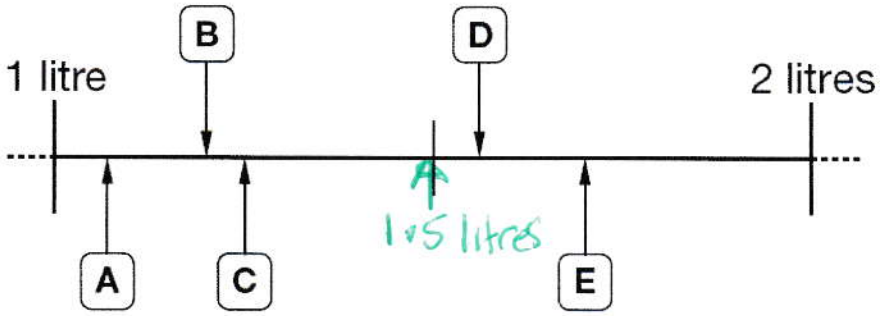

Here are five letters on a scale.

[2012]

Match each letter to one of the capacities in the list below.

1200 *ml* [1.2 LITRES]	B
1.7 *l*	E
$1\frac{1}{4}$ *l* [1.25 LITRES]	C
1560 *ml* [1.56 LITRES]	D
1.07 *l*	A

[2 marks]